Activity 5 Assessment

Determining Range and Measures of Central Tendency

Creating and Interpreting Graphs

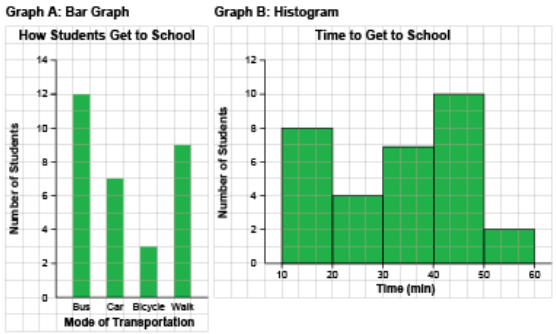

Uses common attributes (basic shape, scale, titles, and labels) to create different graph types.

"I created a bar graph and a histogram about getting to school."

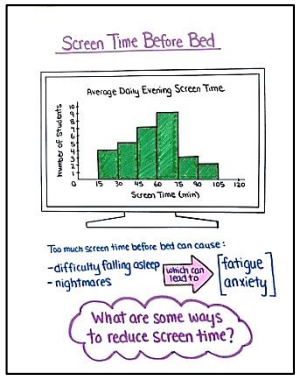

Chooses graph types based on the data (e.g., line graphs, histograms) and justifies choice.

"I created a histogram to show the amount of screen time students have in the evening. Since my audience is Grade 6 students, I made the graph look more fun and engaging by drawing the histogram in a TV screen."

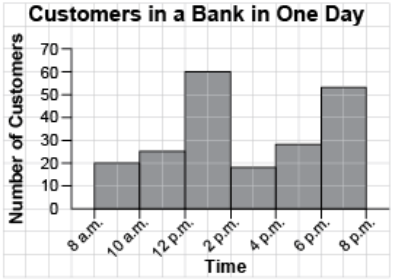

Uses graphs to answer some questions within and beyond the data.

"I drew lines to find how old Benji was when he was 80 cm tall: about 2 years 9 months. I assumed Benji continued to grow at the same rate and estimated he would be about 125 cm tall at age 11."

Observations/Documentation

Copyright © 2022 Pearson Canada Inc.
The right to reproduce or modify this page is restricted to purchasing schools.
This page may have been modified from its original.

Activity 5 Assessment

Determining Range and Measures of Central Tendency

Creating and Interpreting Graphs (cont'd)

Uses attributes of graph and measures of central tendency to draw some conclusions.	Analyzes data, draws conclusions, and makes convincing arguments.	Fluently solves problems by graphing data and interpreting the results.
Brad had these practice times, in seconds, for the 400-m sprint: 73, 64, 55, 81, 68, 62, 57, 64 "I determined the range: 26; mode: 64; median: 64; mean: 65.5. Brad's average practice time is about 64 s."	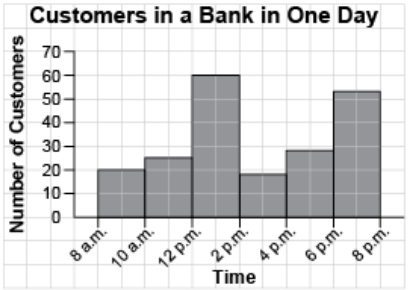 "I would use the data to convince the bank to have more staff on between 12 noon and 2 p.m. and between 6 p.m. and 8 p.m. as that is when the bank is busiest."	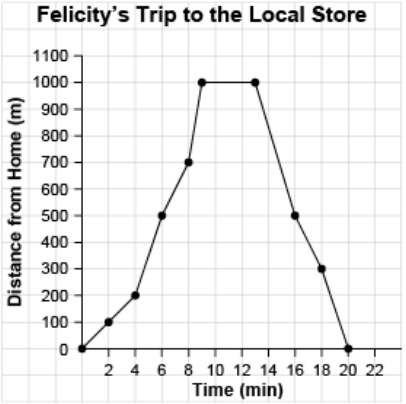 "From the graph, I see Felicity spent 4 minutes at the store as her distance from home did not change."

Observations/Documentation

Copyright © 2022 Pearson Canada Inc.
The right to reproduce or modify this page is restricted to purchasing schools.
This page may have been modified from its original.