# Activity 11 Assessment

## Transformations on a Coordinate Plane

| Locating and Mapping Shapes in 1st Quadrant of the Cartesian Plane | | |
|---|---|---|
| Describes the location of 2-D shape/objects on the grid.<br> 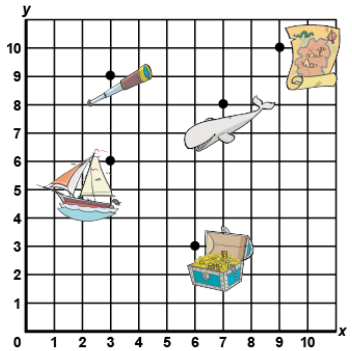 <br>"The treasure chest is located at (6,3)." | Describes translations of points by describing distance, direction, and coordinates.<br> 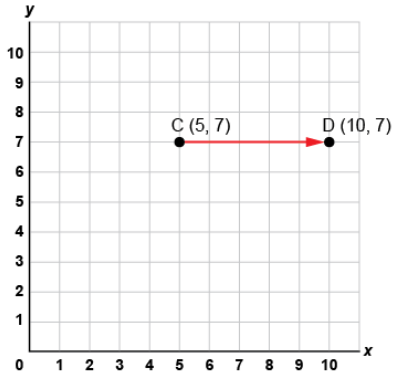 <br>"I plotted the point C(5, 7), then translated it right 5 squares to C'(10, 5). The *x*-coordinate increased by 5." | Plots and locates points on a grid using various scales and labels the coordinates.<br> 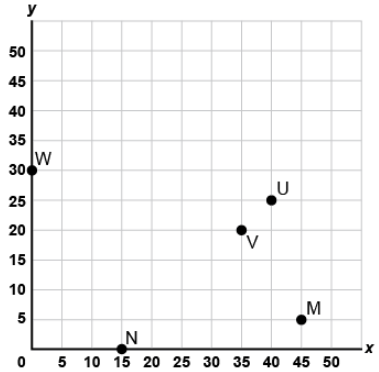 <br>"To plot each point, I counted by 5s along each axis and labelled the coordinates: W(0,30), N(15,0), V(35,20), U(40,25), M(45,5)." |
| **Observations/Documentation** | | |
| | | |


Copyright © 2022 Pearson Canada Inc.
The right to reproduce or modify this page is restricted to purchasing schools.
This page may have been modified from its original.

# Activity 11 Assessment

## Transformations on a Coordinate Plane

### Locating and Mapping Shapes in 1st Quadrant of the Cartesian Plane (cont'd)

Translates or reflects shapes and labels coordinates of the image.

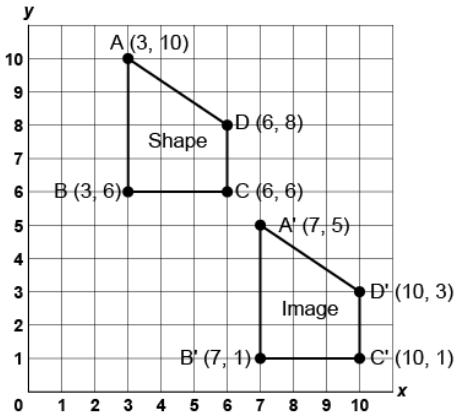


"I translated the quadrilateral right 4 squares, then down 5 squares. The *x*-coordinate of each vertex of the image increased by 4 and each *y*-coordinate decreased by 5."

Analyzes and locates the vertices of 2-D shapes before and after rotations.

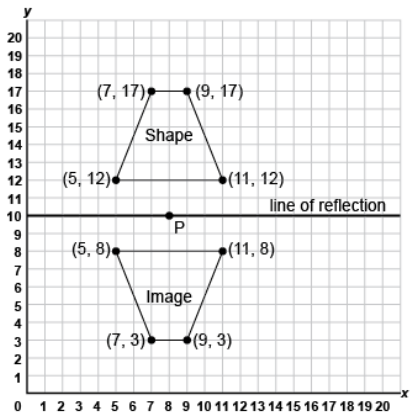


"I rotated the shape 180° about P(8, 10). I chose point P because it is on the line of symmetry of the trapezoid, so when I rotate it 180°, the image is also a reflection."

Visualizes and predicts the location of 2-D shapes after transformations using various scales.

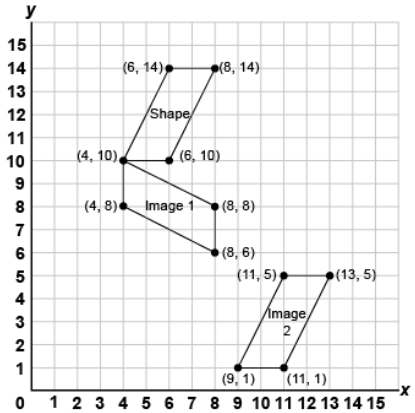


"I visualized and predicted the location of the image after different transformations and identified the coordinates. Image 1 is a rotation 90° clockwise, and Image 2 is a translation right 5 squares, down 9 squares."

### Observations/Documentation


Copyright © 2022 Pearson Canada Inc.

The right to reproduce or modify this page is restricted to purchasing schools.
This page may have been modified from its original.