Activity 4 Assessment

Translating Polygons on a Cartesian Plane

Location and Transformations in the Cartesian Plane			
Reads and interprets the Cartesian plane. 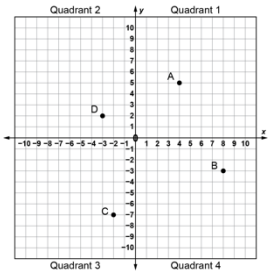 "The *x*-axis looks like a horizontal number line and the *y*-axis looks like a vertical number line, and the two number lines intersect."	Locates points on a Cartesian plane using ordered pairs. 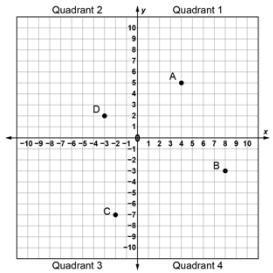 "Point A is at (4, 5), Point B is at (8, -3), Point C is at (-2, -7), and Point D is at (-3, 2)."	Uses coordinates to plot points on a Cartesian plane. 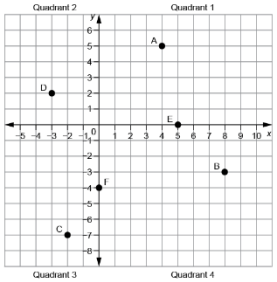 "I plotted Point E(5, 0) and Point F(0, –4)."	Models and describes the location of the vertices of a polygon in the Cartesian plane using coordinates. 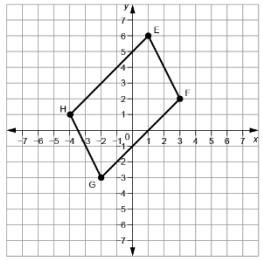 "I drew a parallelogram. Its vertices are at E(1, 6), F(3, 2), G(–2, –3), and H(–4, 1)."
Observations/Documentation			

Copyright © 2024 Pearson Canada Inc.
The right to reproduce or modify this page is restricted to purchasing schools.
This page may have been modified from its original.

Activity 4 Assessment

Translating Polygons on a Cartesian Plane

Location and Transformations in the Cartesian Plane (cont'd)			
Describes and performs transformations of polygons on a Cartesian plane.	Identifies transformation used to move a polygon on a Cartesian plane.	Relates the coordinates of a polygon and its image after a translation, reflection, or rotation.	Flexibly visualizes and predicts where the image of a polygon will be after a transformation.
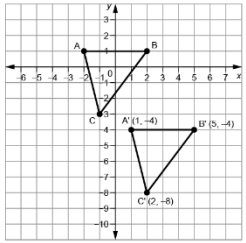 "I translated △ABC right 3 squares and down 5 squares to get △A'B'C'."	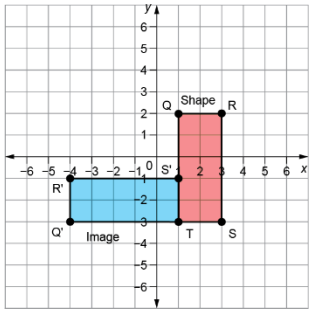 "The shape was rotated 90° counterclockwise about T to get the image. The shape and its image are congruent but have different orientations."	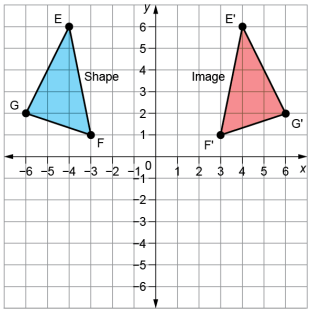 "After a reflection in the *y*-axis, the *x*-coordinates of the vertices change sign, and the *y*-coordinates stay the same."	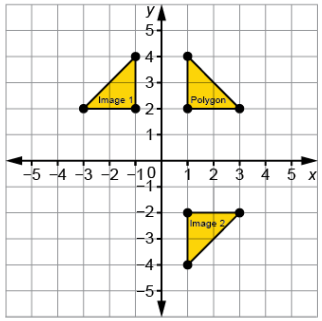 "I can picture the Polygon's reflection, Image 1, on the other side of the *y*-axis, and the Polygon's reflection, Image 2, on the other side of the *x*-axis. Each time, matching vertices will be the same distance from the line of reflection and the polygon, and its image will have opposite orientations."
Observations/Documentation			

Copyright © 2024 Pearson Canada Inc.
The right to reproduce or modify this page is restricted to purchasing schools.
This page may have been modified from its original.